108 Days Online Coaching Day (13)~14/01/2021, THURSDAY

PERCENTAGE

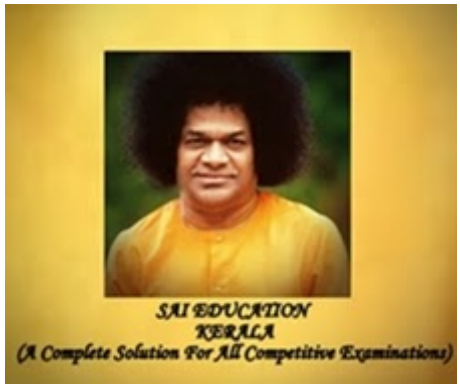

NAME OF THE CANDIDATE *

M3

PLACE OF THE CANDIDATE *

KANNUR

PLEASE ENTER YOUR WHAT'S APP NO(JOINED IN THE SAI EDN OCT PLATFORM) *

000

PLEASE WATCH THE ONLINE CLASSES CAREFULLY AND NOTE DOWN IT IN YOUR DIARY BEFORE SENDING THE ANSWERS

https://www.youtube.com/watch?v=eYWN-j5bl4U
https://www.youtube.com/watch?v=xHSoo6DPmJ0
https://www.youtube.com/watch?v=NWXb79oZ850

Q.1 . A student has to obtain 33% of the total marks to pass. He got 125 marks and failed by 40 marks. The maximum marks are : * 1 point

- (●) 500
- ( ) 600
- ( ) 800
- ( ) 1000

Q.2. What percentage of a day in 6 hours? * 1 point

- ( ) 4%
- ( ) 52%
- ( ) 50%
- (●) 25%

Q.3. If 75% of a number is added to 75, then the result is the number itself. The number is : * 1 point

- ( ) 100
- ( ) 400
- ( ) 200
- (●) 300

Q.4 What percent of 7 is 84? *

1 point

- ○ 1100%
- ◉ 1200%
- ○ 1260%
- ○ 1300%

Q.5. What percent of 7.2 kg is 18 gms ? *

1 point

- ○ .75%
- ◉ .25%
- ○ .5%
- ○ 1%

Q.6. The ratio 5:20 expressed as percent equals to *

1 point

- ○ 50%
- ○ 75%
- ◉ 25%
- ○ 20%

Q.7. Half of 1 percent written as decimal is * 1 point

- (●) 0.005
- ( ) 5
- ( ) 0.5
- ( ) 0.05

Q .8: Evaluate 28% of 450 + 45% of 280 * 1 point

- (●) 252
- ( ) 262
- ( ) 232
- ( ) 242

Q .9: Arun gave his sister 40 % of his pocket money and was left with Rs. 8. What is his pocket money (in Rs.)? * 1 point

- ( ) 11.20
- (●) 13.33
- ( ) 12.80
- ( ) 20

Q .10: Sudhir ate 20 % of the bananas and 30 % of the apples. If there were 40 bananas and 20 apples, how many fruits did he eat? *

1 point

- (●) 14
- ( ) 18
- ( ) 16
- ( ) 15

Q .11: A shopkeeper bought 600 oranges and 400 bananas. He found 15% of oranges and 8% of bananas were rotten. Find the percentage of fruits in good condition. *

1 point

- ( ) 82.6%
- (●) 87.8%
- ( ) 89.2%
- ( ) 86.4%

Q 12: If 15% of x = 20% of y, then x:y is ___? *

1 point

- ( ) 5:4
- ( ) 3:5
- (●) 4:3
- ( ) 5:3

Q .13. 45% of 750 - 25% of 480 = ? *

1 point

- (●) 217.50
- ( ) 337.50
- ( ) 376.21
- ( ) 120

Q .14: 40% of 75 + 80% of 25 = K% of 250. Find the value of K? *

1 point

- (●) 20
- ( ) 10
- ( ) 30
- ( ) 35

Q. 15: The difference of two numbers is 20% of the larger number, if the smaller number is 20, then the larger number is : *

1 point

- ( ) 15
- (●) 25
- ( ) 45
- ( ) 35

Q .16 . 96% of the population of a village is 23040. The total population of the village is ? * 1 point

- ○ 26520
- ○ 32500
- ○ 28420
- ◉ 24000

Q. 17: A number, when 35 is subtracted from it, reduces to its 80 percent. What is four - fifth of that number ? * 1 point

- ○ 175
- ○ 135
- ◉ 140
- ○ 95

Q. 18. What percent of a day is 3 hours? * 1 point

- ○ 14.9%
- ○ 11.4%
- ○ 15.6%
- ◉ 12.5%

Q 19: A number increased by 30% gives 390. The number is. *

1 point

- (●) 300
- ( ) 180
- ( ) 380
- ( ) 420

Q. 20: If 35% of a number is 24 less than 50% of that number, then the number is ? *

1 point

- (●) 160
- ( ) 80
- ( ) 120
- ( ) 100

THANK YOU

This content is neither created nor endorsed by Google.

Google Forms